Topic 16 – Similar Shapes

1.

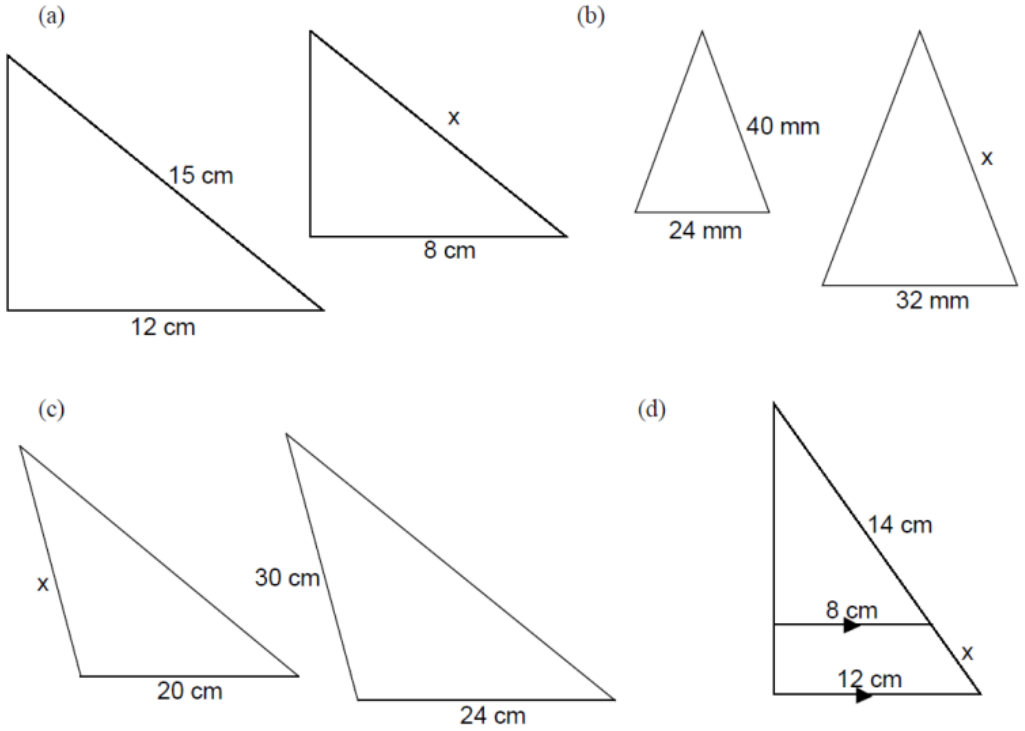

Each set of triangles below is similar. Calculate x.

2.

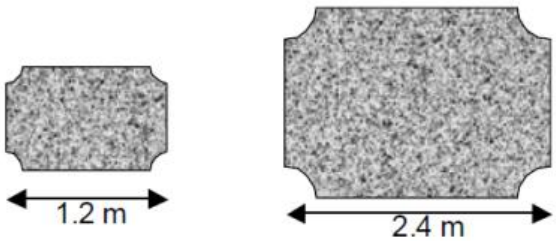

Two kitchen worktops are similar in shape.
The area of the smaller worktops is 6.8 m^2.

Calculate the area of the larger worktop.

3.

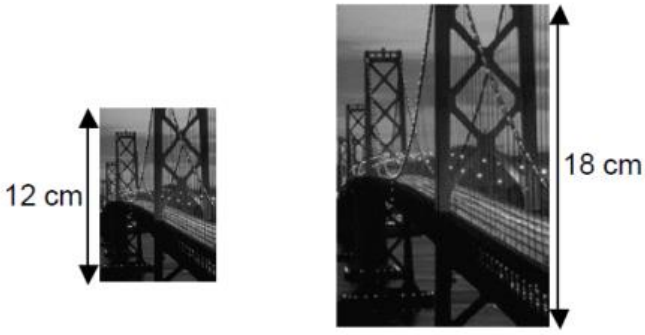

A photograph and its enlargement are similar in shape.
The smaller photograph has an area of 56 cm^2 .

Calculate the area of the larger photograph.